NAIRA BOOKSTORE LIMITED

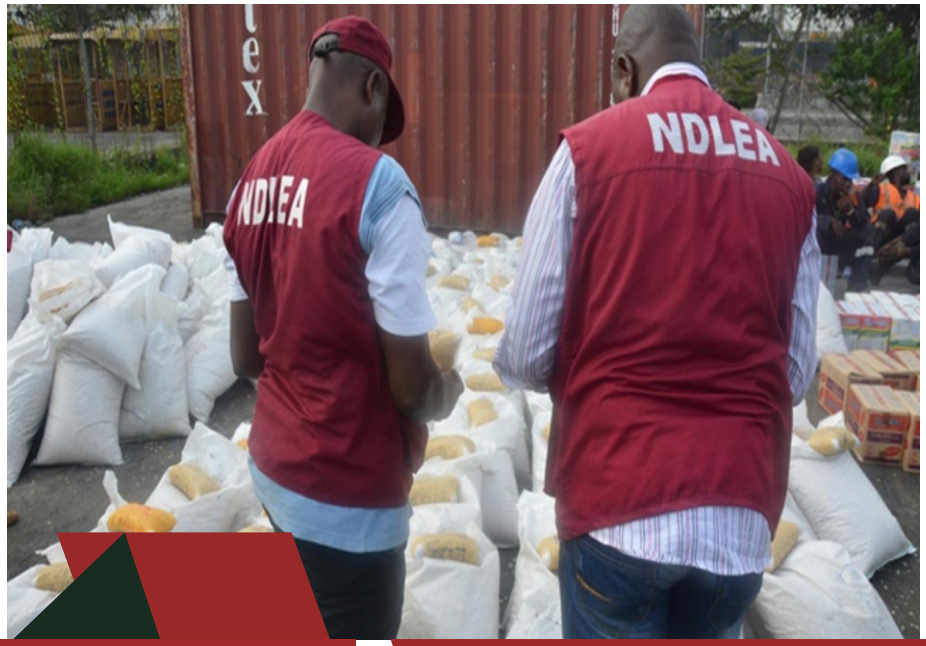

National Drug Law Enforcement Agency (NDLEA) Past Questions & Answers

Mathematics
English Language
General Knowledge

+2348141171945
Info@nairabookstore.com
Nairabookstore.com
Nairabookstore
Nairabookstore
Nairabookstore

Content

Introduction 2
Mathematics 3
English Language.....35
General Knowledge.....47

INTRODUCTION

This e-book is a compilation of the National Drug Law Enforcement Agency (NDLEA) recruitment past questions and answers.

National Drug Law Enforcement Agency (NDLEA) recruitment past questions and answers has been compiled to help those sitting for National Drug Law Enforcement Agency (NDLEA) recruitment test in Nigeria.

This ebook will give you an insight on how National Drug Law Enforcement Agency (NDLEA) set their questions and the format they use for NATIONAL DRUG LAW ENFORCEMENT AGENCY (NDLEA) recruitment.

Using this eBook would give you an edge over others. National Drug Law Enforcement Agency (NDLEA) aptitude test questions comprise of Mathematics, English questions and specialized fields like Finance/Social Sciences, General Engineering, General Sciences, Information Technology and Medical Questions.

These are past questions gathered from a reliable source. It will give you an insight into past exams conducted by the National Drug Law Enforcement Agency (NDLEA).

Knowing what to expect and practicing over and over would help you develop an effective test strategy; improve your speed, accuracy and confidence.

This Past Question material has over 150 questions and comprise of Mathematics, English and General Knowledge.

Preparing with these past questions will give you an insight into the past exams conducted by the National Drug Law Enforcement Agency (NDLEA) and also give an edge over your competitors, also there is a possibility you might come across the some of these past questions in the exam.

The general knowledge part of this e-book contains past questions from English, mathematics and general knowledge.

Mathematics Past Questions And Answers

1) A rectangle is twice as long as it is wide. If the width is a, what is the length of a diagonal?

A. $a\sqrt{2}$

B. $a\sqrt{3}$

C. $a\sqrt{5}$

D. 3a

E. 5a

Solution

Draw a diagram and label it. Use the Pythagorean theorem to find d, the length of the diagonal: $a^2 + (2a)^2 = d^2 \Rightarrow a^2 + 4a^2 = d^2 \Rightarrow 5a^2 = d^2 \Rightarrow d = a\sqrt{5}$.
The answer is (C).

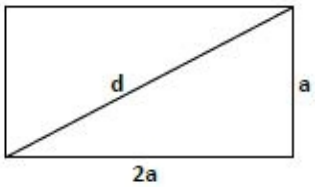

2) Last year Jose sold a painting for $2000. If he made 25% profit on the sale, how much had he paid for the painting?

A. $1200

C. $1500

C. $1600

D. $2400

E. $2500

Jose made 25% profit, so if he bought the painting for x, he sold it for: x + 0.25x = 1.25x = 2000 ⇒x = 2000 ÷ 1.25 = 1600.
The answer is (C).

3) In the figure below what is the value of b?

A. 30

B. 36

C. 45

D. 60

E. 72

Since vertical angles have the same measure, c = d, d = a, and b = a – b a = 2b.
Therefore, c = d = a = 2b. Also, the sum of the measures of all six angles is 3600,
so a + b + c + d + a – b + d = 2a + c + 2d = 360. Replacing c, d, and a by 2b yields
10b = 360 ⇒b =36.
The answer is (B).

4) A lacrosse team raised some money. The members used 74% of the money to buy uniform, 18% for equipment, and the remaining $216 for a team party. How much money did they raise?

A. 2400

B. 2450

C. 2500

D. 2600

E. 2700

SINCE 74% + 18% = 92%, THE $216 spent on the party presents the other 8 % 0f the money raised. Then: 0.08m = 216 ⇒ m = 216 ÷ 0.08 = 2700. The answer is (E).

5) In the figure below, what is the sum of the degree measures of all of the marked angles?

A. 600

B. 620

C. 700

D. 720

E. 750

Each of the 10 marked angles is an exterior angle of the pentagon. If you take one angle at each vertex, the sum of the degree measures of those five angles is 360; the sum of the degree measures of the other five also is 360: 360 + 360 = 720.
The answer is (720).

6) In the figure below, ABCD is a parallelogram. What is the value of y – z?

A. 50

B. 55

C. 60

D. 65

E. 70

The sum of the degree measures of two consecutive angles of a parallelogram is 180, so 180 = (3x – 5) + (2x – 15) = 5x – 20 ⇒ 5x = 200 ⇒ x =40. Since opposite angles of a parallelogram are equal, y = 3x – 5 = 115 and z = 2x – 15 = 65. Then y – z = 50. The answer is (50).

7) If the length of a rectangle is 4 times its width, and if its area is 144, what is its perimeter?

A. 6

B. 24

C. 30

D. 60

E. 96

Solution

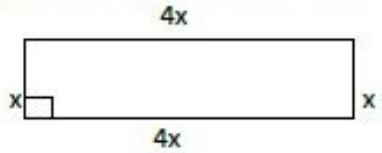

Draw a diagram and label it.

Since the area is 144, then: $144 = 4x^2 \Rightarrow x^2 = 36 \Rightarrow x = 6$. The width is 6, the length is 24, the perimeter is 60. **The answer is (D).**

8) If the measures of the angles of a triangle are in the ratio of 1:2:3, and if the perimeter of the triangle is 30 + 10 (3)½, what is the length of the smallest side?

A. 20

B. 18

C. 15

D. 12

E. 10

Solution

If the measures of the angles are in the ratio of 1:2:3, then, $x + 2x\ 3x = 180 \Rightarrow 6x = 180 \Rightarrow x = 30$. The triangle is a 30-60-90 right triangle, and the sides are a, 2a, and $a\sqrt{3}$. The perimeter therefore is $3a + a\sqrt{3} = a(3 + \sqrt{3})$, so $a(3 + \sqrt{3}) = 30 + 10\sqrt{3} = 10(3 + \sqrt{3}) \Rightarrow a = 10$. **The answer is (10).**

9) What is the area of Triangle ABC?

A. 350

B. 360

C. 370

D. 375

E. 390

The area of Triangle CDE = 0.5(8)(15) = 60. Since the ratio of similitude for the two triangles (as calculated in solution C15) is 2.5, the area of Triangle ABC is (2.5)2 times the area of CDE: (2.5)2 × 60 = 6.25 × 60 = 375. The answer is (375).

10) What is the perimeter of Triangle ABC?

A. 80

B. 85

C. 95

D. 100

E. 105

Solution

By the Pythagorean theorem, 82 + 152 = (CE)2 (CE)2 = 64 + 225 = 289 CE = 17. Then the perimeter of CDE = 8 + 15 + 7 = 40. Triangles ABC and CDE are similar (each has a 900 angle, and the vertical angle at C are congruent). The ratio of similitude is = 2.5, so the perimeter of ABC is 2.5 × 40 = 100. The answer is (100).

11) If the difference between the measures of the two smaller angles of a right triangle is 200, what is the measure, in degrees, of the smallest angle?

A. 30

B. 35

C. 40

D. 45

E. 50

Solution

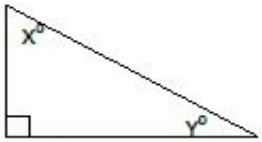

. Draw a diagram and label it. Write the equations, letting x = larger angle and Y = smaller angle:

$$x + y = 90$$
$$+\ x - y = 20$$

. Add the equations:

$$2x = 110$$

Then x = 55, and y = 90 – 55 = 35. **The answer is (35).**

12. What is the perimeter of Triangle ABC

A. 48

B. $48 + 12\sqrt{2}$

C. $48 + 12\sqrt{3}$

D. 72

E. It cannot be determined from the information given

Solution

Triangle ADB is a right angle triangle whose hypotenuse is 15 and one whose leg is 9, so this is a 3x-4x-5x triangle with x = 3, and AD = 12. Now ADC is a 30-60-90 triangle, whose shorter leg is 12. Hypotenuse AC is 24, and leg CD is $12\sqrt{3}$, so the perimeter is $24 + 15 + 9 + 12\sqrt{3} = 48 + 12\sqrt{3}$. **The answer is C.**

13) What is the area of Triangle BED in the figure below were ABCD is a triangle?

A. 12

B. 24

C. 36

D. 48

E. 60

You can calculate the area of the rectangle and subtract the area of the two white right triangles, but don't. The shaded area is a triangle whose base is 4 and whose height is 12. The area is (4)(12) = 24. The answer is (B).

14) What is the value of PS in the triangle below?

A. $5\sqrt{2}$

B. 10

C. 11

D. 13

E $12\sqrt{2}$

Use the Pythagorean Theorem twice, unless you recognize the common right triangle in the figure. Since PR = 20 and QR = 16, PQR is a 3x-4x-5x right triangle with x = 4. Then PQ = 12, and PQS is a right angle triangle whose legs are 5 and 12. The hypotenuse, PS, therefore is 13. The answer is (D).

15)

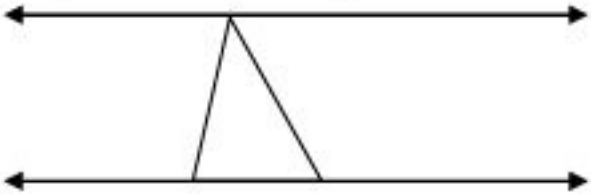

In the figure below, lines k and l are parallel. What is the value of y – x?

A. 40

B. 45

C. 50

D. 55

E. 57

Solution
Since lines l and k are parallel, the angle marked y in the given diagram and the sum of the angles marked x and 45 are equal:
Y = x + 45 y – x = 45.the answer is (45).

16) In an office there was a small cash box. One day Ann took half of the money plus $1 more. Then Dan took half of the money plus $1 more. Stan then took the remaining $11. How many dollars were originally in the box?

A. $50

B. $45

C. $42

D. $40

E. $38

Solution
You can avoid some massy algebra by working backwards. Put back the $11 Stan took; then put back the extra $1 that Dan took. There is now $12, which means that, when Dan took his half, he took $12. Put that back. Now there is $24 in the box. Put back the extra $1 that Ann took. The box now has $25, so before Ann took her half, there was $50. The answer is ($50).

17) Each of the 10 players on the basketball team shot 100 free throws, and the average number of baskets made was 75. When the highest and lowest scores were eliminated the average number of baskets for the remaining 8 players was 79.What is the smallest number of baskets anyone could have made?

A. 22

B. 20

C. 18

D. 16

E. 14

Since the average of all 10 players was 75, the total number of baskets made was 10 × 75 = 750. Also, since 8 of the player had an average of 79, they made a total of 8 × 79 = 632 points. The other 2 players, therefore, made 750- 632 = 118 baskets. The most baskets that the player with the highest number could have made was 100, so the player with the lowest number had to have made at least 18. The answer is 18.

18) Karen played a game several times. She received $5 every time she won and had to pay $2 every time she lost. If the ratio of the number of times she won to the number of times she lost was 3:2, and if she won a total of $66, how many times did she play the game?

A. 30

B. 35

C. 40
D. 45

E. 48

Karen won 3x times and lost 2x times, and thus played a total of 5x games. Since she got $5 every time she won, she received $5(3x) = $15x. Also, since she paid $2 for each loss, she paid out $2(2x) = $4x. Therefore, her net winning were $15x – 4x = $11x, which you are told was $66. Then, 11x = 66 ⇒ x = 6, and so 5x = 30.
The answer is 30

19) Since 1950, when martin graduated from high school, he has gained 2 pounds every year. In 1980 he was 40% heavier than in 1950. What percent of his 1995 weight was his 1980 weight?

A. 80

B. 85

C. 87.5

D. 90

E. 95

Solution
Let x = Martin's weight in 1950. By 1980, he had gained60 pounds (2 pounds per year for 30 years) and was 40% heavier:
60 = 0.40x x = 60 ÷ 0.4 = 150. In 1980, he weighed 210 pounds, 15 years later, in 1995, he weighed 240:
210/240= 7/8= 87.5%. The answer is C.

20) Henry drove 100 mile to visit a friend. If he had driven 8 mile per hour faster than he did, he would have arrived in of the time he actually toke. How many minute did the trip take?

A. 100

B. 120

C. 125

D. 144

E. 150

Solution

Let t = time, in hours, and r = rate, in miles per hour, that Henry drove. Then: $t = \frac{100}{r}$ and $\frac{5}{6}t = \frac{100}{r+8}$. Multiply the second equation by $\frac{6}{5}$:
$\frac{6}{5}\left[\frac{5}{6}t\right] = \frac{6}{5}\left[\frac{100}{r+8}\right] \Rightarrow t = \frac{600}{5r+40}$, so Cross multiply: 500r + 4000 = 600r ⇒ 100r = 4000 ⇒ r = 40.
Henry drove at 40 miles per hour, and the trip took 100 ÷ 40 = 2.5 hours = **150 minutes.** (Had he driven at 48 miles per hour, the trip would have taken 125 minutes.). The answer is **E.**

21) Two printing presses working together can complete a job in 2.5 hours. Working alone, press A can do the job in 10 hours. How many hours will press B take to do the job by itself?

A. 10/3

B. 4

C. 5

C. 25/4

E. 15/12

Solution

Let x = number of hours press B would take working alone.

	Press A Alone	Press B Alone	Together
Part of job that can be Completed in 1 hour	$\frac{1}{10}$	$\frac{1}{x}$	$\frac{1}{2.5}$
Part of the job can be Completed in 2.5 hours	$\frac{2.5}{10}$	$\frac{2.5}{x}$	1

- Write the equation: $\frac{2.5}{10} + \frac{2.5}{x} = 1$

Multiply each term by 10x: 2.5x + 25 = 10x
.Subtract 2.4x from each other: 25 = 7.5x
. Divide each side by 7.5: x = 3 hours. The answer is A.

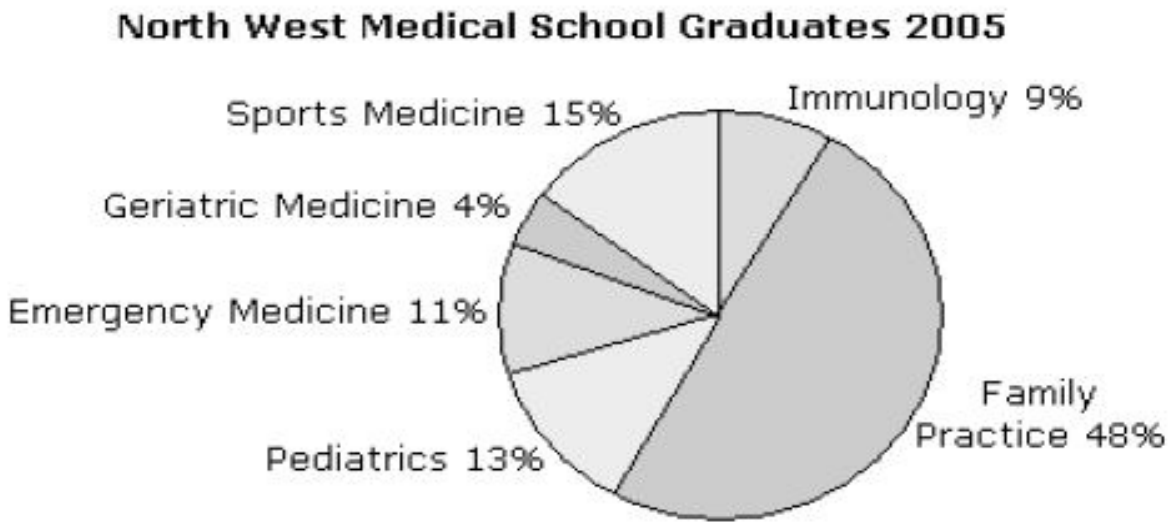

The table above shows the specializations of North West Medical School graduates in 2005. Percentages have been rounded to the nearest whole number. One hundred and nineteen students graduated that year. Use this information to answer the following.

22) If seven students changed their specialization from family practice to paediatrics, approximately what fraction of students would then be specializing in paediatrics?

A. 1/7
B. 1/4
C. 1/7
D. 1/5
E. 1/15

Answer: D

Explanation: Thirteen percent of 119 students (119/100) * 13 = 15 specialized in paediatrics. If 7 students joined them then there would be 22 students studying it. This equates to 22/119 = 0.18 which is approximately 1/5.

23) What is the approximate ratio of students specializing in sports medicine, emergency medicine and family practice?

A. 6:4:10
B. 1:4:5
C. 2:8:10
D. 3:2:10
E. 3:2:5

Answer: D

Explanation: The ratio of students specializing in each is (15:11:48) which approximates to 3:2:10.

24) One twelfth of the students who chose to specialize in family practice plan to work abroad. How many is this?

A. 7
B. 8
C. 5
D. 9
E. 3

Answer: C

Explanation: Forty eight percent of 119 students (119/100) * 48 = 57 specialized in family practice. One twelfth of these equates to 57/12 = 5 who planned to work abroad.

25) How many students decided to specialize in immunology?

A. 9
B. 11
C. 14
D. 7
E. 15

Answer: B

Explanation: Nine percent of 119 students decided to specialize in immunology. This equates to (119/100) * 9 = 11 students

Spend by Client $

Clients	Marketing	Personnel
Aardvark Cellular	21,340	22,749
Blue Arrow	11,222	10,437
Cresent Moon	6,543	5503
L-Tech	980	782
Connect Seven	1,342	1143

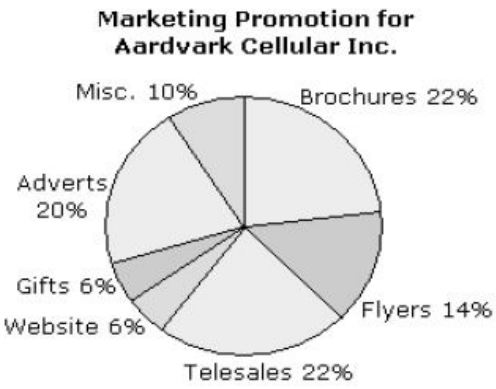

The table above shows the amount spent by Ace Marketing Consultancy to promote their clients. 'Marketing' spend does not include the time of any Ace employees, this is billed separately as 'Personnel'. Use this information to answer the following questions.

26) Approximately what percentage of Ace Marketing's total business is accounted for by their three smallest clients?

A. 18%
B. 17%
C. 20%
D. 16%
E. 22%

Answer: C

Explanation: The total value of Ace's business is $41,427 (marketing) plus $40,614 (personnel) which gives $82,041. Since we know that Aardvark account for 54% of the business, the quickest way to work out how much the three smallest clients account for is to calculate how much Blue Arrow accounts for ($21,659 which is 26%), add this to the
54% to give 80%, which leaves 20% to be accounted for by the smallest three

27) Approximately what percentage of Ace Marketing's total business is for Aardvark Cellular?

A.49%
B. 57%
C. 50%
D. 54%
E. 56%

Answer: D

Explanation: The total value of Ace's business is $41,427 (marketing) plus $40,614 (personnel) which gives $82,041. Aardvark Cellular account for (21,340+22,749 =) $44,089.
This equates to (44,089/82,041) * 100 = 54%.

28) If flyers for Aardvark Cellular cost $150 per thousand. Approximately, how many thousand have been produced?

A. 23
B. 20
C. 17
D. 14
E. 18

Answer: B

Explanation: Fourteen percent of $21,340 was spent on flyers for Aardvark Cellular. This equates to (21340/100) * 14 = $2,987. If flyers cost $150 per thousand then approximately (2987/150 =) 20,000 have been produced.

29) If Ace charges their clients cost price plus 20%, how much will they bill Aardvark Cellular for their website?

A. $1,536
B. $1,174
C. $1,744
D. $1,280
E. $1,474

Answer: A

Explanation: Six percent of $21,340 was spent on the website for Aardvark Cellular. This equates to (21340/100) * 6 = $1,280. If Ace add 20% then they will bill Aardvark for $1,280 * 1.2 = $1,536.

30) Approximately how much was spent by on brochures for Aardvark Cellular?

A. $4,994
B. $4,774
C. $4,632
D. $4,694
E. $4,624

Answer: D

Explanation: Twenty two percent of $21,340 was spent on brochures for Aardvark Cellular. This equates to (21340/100) * 22 = $4,694.

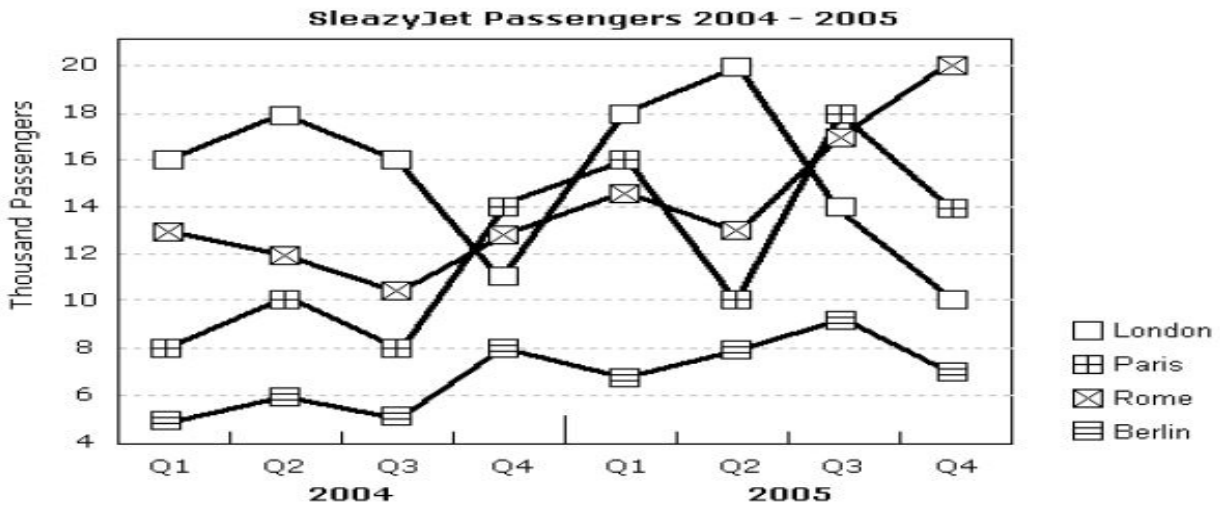

The table above shows the numbers of passengers flying from New York to four European capital cities by low cost airline SleazyJet. These numbers have been rounded to the nearest thousand. Use this information to answer the following questions.

31) Approximately, what fraction of passengers who travelled in Q4 2005 flew to Berlin?

A. 1/8
B. 1/4
C. 1/7
D. 1/5
E. 1/15

Answer: C

Explanation: The number of passengers travelling in Q4 2005 was:
London 10,000
Paris 14,000
Rome 20,000
Berlin 7,000
This gives a total of 51,000 of whom 7,000 were travelling to Berlin.
This equates to (7,000/51,000 = 1/7.

32) How many more passengers travelled to Rome in Q2 2005 than in the same quarter the previous year?

A. 5,000
B. 4,000
C. 3,000
D. 2,000
E. 1,000

Answer: E

Explanation: The number of passengers travelling in to Rome Q2 2004 was 12,000.
The number of passengers travelling in to Rome Q2 2005 was 13,000.
Therefore 1,000 more passengers travelled in Q2 2005.

33) What was the ratio of passengers travelling to London and Paris in Q2 2004?

A. 2.2:1
B. 1.8:1
C. 2:1

D. 0.75:1
E. 1:2

Answer: B

Explanation: The number of passengers travelling in to London Q2 2004 was 18,000.
The number of passengers travelling in to Paris Q2 2004 was 10,000.
This equates to a ratio of 1.8:1

34) How many passengers travelled in Quarter 4 2004?

A. 46,000
B. 44,000
C. 43,000
D. 45,000
E. 42,000

Answer: A

Explanation: The number of passengers travelling in Q4 2004 was:
London 11,000
Paris 14,000
Rome 13,000
Berlin 8,000
This gives a total of 46,000.

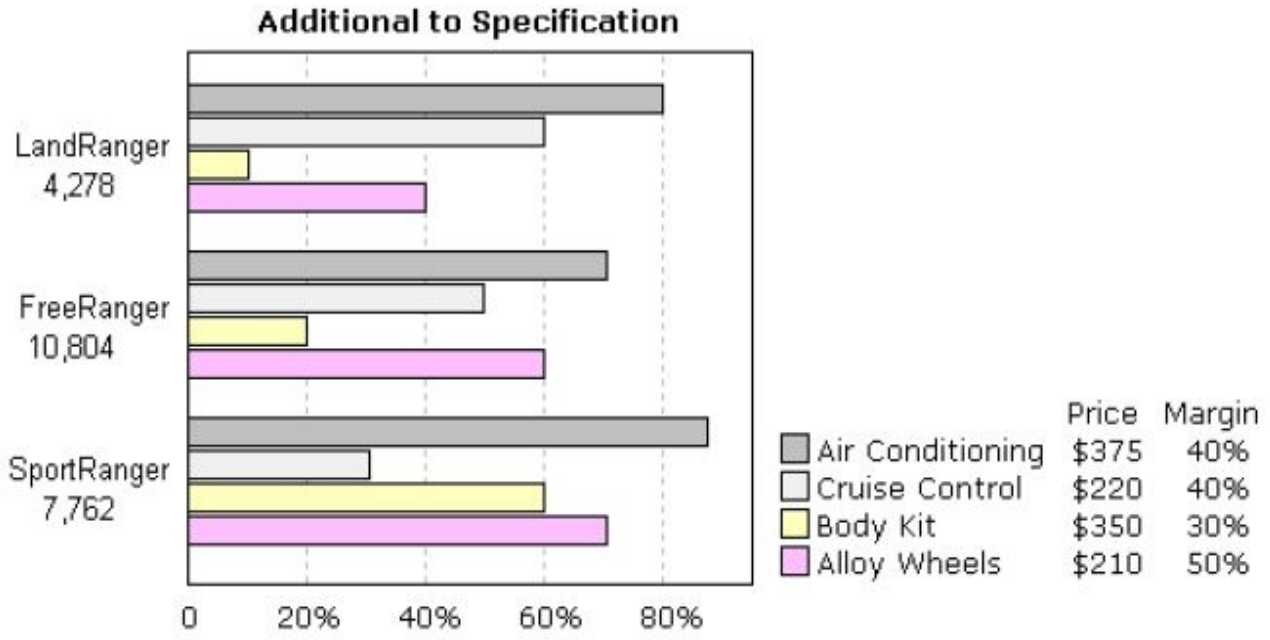

The table above shows the total sales figures for three models of SUV. It also shows the percentage of customers who specified additional equipment when buying from the dealer network. Use this information to answer the following questions.

35) How much extra profit would be generated if dealers doubled the number of Body Kits fitted when they sold a FreeRanger?

A. $2,268
B. $4,534
C. $1,130
D. $1,238
E. $226

Answer: A

Eplanation: Twenty percent of the 10,804 FreeRangers sold (2,161) were fitted with body kits. The total revenue generated was 2,161 * $350 = $756,000. The profit margin on this is 30%, therefore (756,000/100) * 30 =) $2,268. If dealers doubled the number sold then the additional profit would be $2,268.

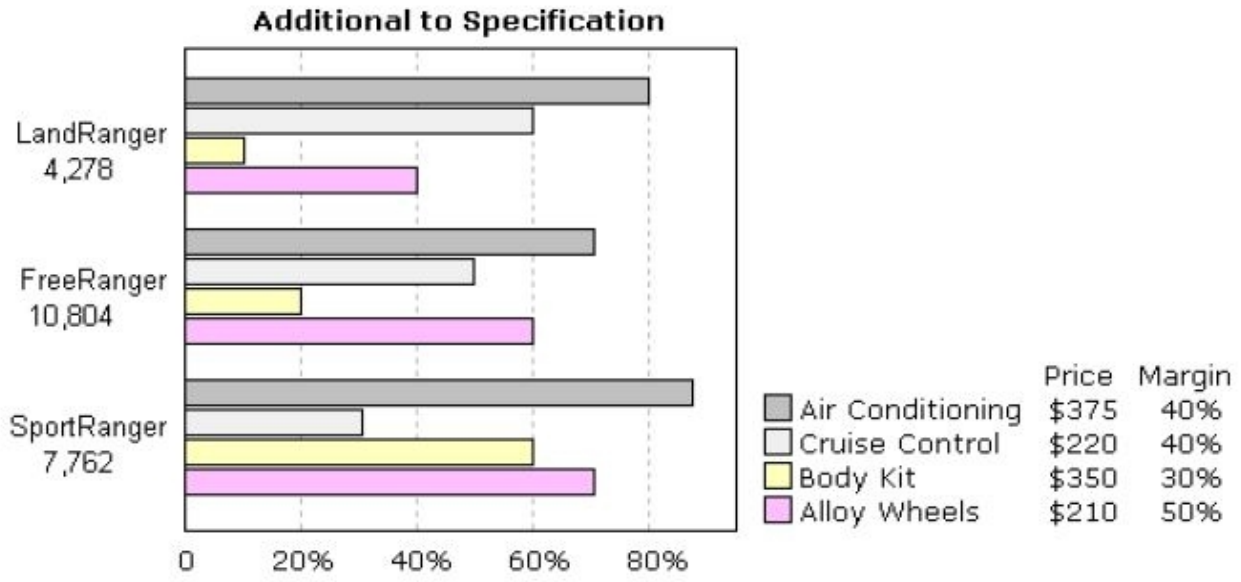

The table above shows the total sales figures for three models of SUV. It also shows the percentage of customers who specified additional equipment when buying from the dealer network. Use this information to answer the following questions.

36) How much profit (margin), in millions of dollars, can be attributed to Cruise Control fitted to the FreeRanger?

A. 0.61
B. 0.48
C. 0.21
D. 4.80
E. 3.60

Answer: B

Explanation: Fifty percent of the 10,804 FreeRanger customers (5,402) specified cruise control. The total revenue generated was 5,402 * $220 = $1.19 million. The profit margin on this is 40%, therefore (1.19/100) * 40 =) $0.48 million.

37) How much profit (margin), in millions of dollars, can be attributed to Body Kits fitted to the SportRanger?

A. 0.49
B. 1.48
C. 4.80
D. 0.36
E. 0.21

Answer: A

Explanation: Sixty percent of the 7,762 SportRangers sold (4,657) were fitted with body kits. The total revenue generated was 4,657 * $350 = $1.63 million. The profit margin on this is 30%, therefore (1.63/100) * 30 =) $0.49 million

38) How much total revenue, in millions of dollars, did Alloy Wheels generate for FreeRanger sales?

A. 1.41
B. 1.28
C. 1.30
D. 1.36
E. 11.20

Answer: D

Explanation: Sixty percent of the 10,804 FreeRangers sold (6,482) were fitted with alloy wheels. Therefore the total revenue generated was 6,482 * $210 = $1.36 million.

39) How many customers specified cruise control when ordering a FreeRanger?

A. 5,320
B. 2,566
C. 4,861
D. 2,861
E. 5,402

Answer: E

Explanation: Fifty percent of the 10,804 FreeRanger customers (5,402) specified cruise control.

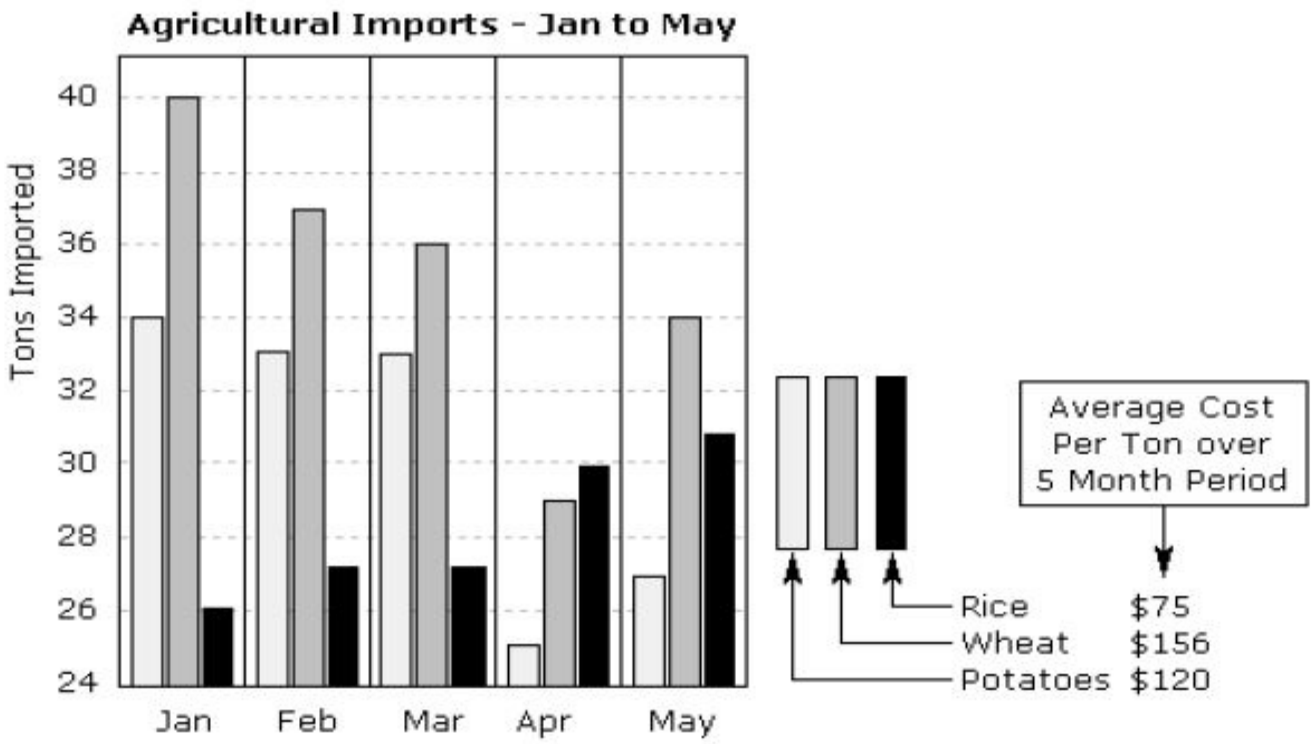

The table above shows agricultural imports for the island of South Cerney for a period of five months. Use this information to answer the following questions

40) Approximately what fraction of the total tonnage of imports is rice?

A. 1/5
B. 1/4
C. 1/3
D. 2/5
E. 3/10

Answer: E

Explanation: Total tonnages imported over the 5 months are as follows:
Rice 141
Wheat 176
Potatoes 152
This means that the total tonnage of imports was 469 tons of which 141 tons were of rice. Therefore (141/469 = 0.3) which is 3/10

41) Identify the missing number at the end of the series.
100, 96, 91, 85, ?

A. 74
B. 75
C. 77
D. 78
E. 79

Answer: D

Explanation: The difference between the numbers in this series increases by 1 each time: -4, -5, - 6, etc. This will produce a difference of -7 between 85 and the next number in the series, which is therefore 78.

42) Identify the missing number at the end of the series.
11, 16, 26, 41, ?

A. 51
B. 56
C. 61
D. 66
E. 46

Answer: C
Explanation: The difference between the numbers in this series increases by 5 each time – 5, 10, 15, etc. This will produce a difference of 25 between 41 and the next number in the series, which is therefore 66.

43) Identify the missing number at the end of the series.
5, 12, 19, 26, ?

A. 31
B. 33
C. 35
D. 34
E. 37

Answer: B

Explanation: The numbers in this series increase by 7 each time. Therefore the next number is 33.

44) Anna bought $4,000 of company stock. She sold 75% of it when the value doubled, and the remainder at four times the purchase price. What was her total profit?

A.$4,000
B. $6,750
C. $6,000
D. $6,500
E. $5,000

Answer: C
Explanation: Anna sold 75% of her stock when it was worth $8000. So she took $6000 cash, leaving her with $2000 worth of stock, which she had purchased for $1000. When this stock increased in value to $4000 she sold it and added this to the first $6000 giving her $10,000 in cash. Subtracting the initial $4000 coat of the stock, Anna has made $6,000.

45) A total of 1600 copies of a CD were sold. 30% were sold at 55% discount, 10% were sold at 30% discount and the remainder were sold at the full price of $7.95. What was the approximate total revenue in dollars?

A. 10,369
B. 10,569
C. 10,569
D. 10,234
E. 10,669

Answer: D
Explanation: Of the 1600 CDs sold:
60% or 960 were sold at $7.95 = $7632
10% or 160 were sold at $5.56 = $889
30% or 480 were sold at $3.57 = $1713
Therefore the total revenue was $10,234

46) Anna and John both receive stock as part of their remuneration. Anna receives $400 worth plus a bonus of 12%. John receives $300 worth plus a bonus of 20%. What is the difference between the values of the two bonuses?

A. $12.00
B.$10.00
C. $20.00

D. $14.00
E. $11.50

Answer: A
Explanation: Anna receives a bonus of ($400 * 0.12 =) $48. John receives a bonus of ($300 * 0.20 =) $60. The difference between their bonuses is therefore $12.

47) Components X,Y and Z are ordered in the ratio 1:5:4. How many Z components will be in an order for 8000 components?

A.3,200
B.1,600
C. 6,400
D. 4,600
E. 1,800

Answer: A

Explanation: The components are ordered in the ratio 1:5:4 and the total order is for 8,000.
To work out the numbers of each add 1+5+4 = 10.
Divide $8,000 by 10 = 800. You can then calculate that the number of Z components will be (800 * 4 =) 3,200.

48) A bank offers 10% per annum interest which is calculated and added at the end of the year. Another bank offers 10% per annum which is calculated and added every six months. What is the difference on a deposit of $800 after one year?

A. $2.00
B. $2.60
C. $2.40
D. $2.20
E. $4.00

Answer: A

Explanation: At the bank paying 10% interest calculated each year, the amount will be $880 ($800 * 1.10) at the end of the first year. At the bank paying 10% per annum added every 6 months, the amount will be $840 ($800 * 1.05) at the end of the first six months and $882 ($840 * 1.05) at the end of the year. Therefore the difference will be $2.00.

49) It costs a manufacturer X dollars per component to make the first 500 components.
All subsequent components cost X÷5 each. When X = $4.50 How much will it cost to manufacture 4,000 components?

A. $5,600
B. $4,600
C. $5,400
D. $5,200
E. $5,450

Answer: C

Explanation: The first 500 components are $4.50 each which gives $2,250. The 3500 subsequent components cost $0.90 each which gives $3,150. Therefore the run of 4000 components will cost $5,400

50) Identify the missing number.

2	6	44	8	10
15	19	?	21	23

A. 72
B. 66
C. 73
D. 57
E. 55

Answer: D

Explanation: The numbers on the bottom row are 13 more than those on the top row. Therefore the missing number is 44 + 13 = 57..

General Knowledge Past Questions And Answers

1) Which of these is a domestic animal.

A. Cat
B. snake
C. Lion
D. Giraffe

Answer A

2) We keep food in the _____ to prevent spoilage.

A. Shelve
B. cupboard

C. Fridge
D. Store

Answer C

3) Scientists perform Experiments in the _____.

A. Library
B. Lavatory
C. Laboratory
D. Lobby

Answer C

4) Which of these seasons of the year is not present in Nigeria?

A. Harmattan
B. Dry
D. Raining
D. Winter

Answer D

5) Which of these options can be used to control plant growth around the house.

A. Genocide
B. herbicide
C. Insecticide
D. Kerosene

Answer B

6) A pedestrian travel on _____.

A. Water
B. Bicycle
C. Foot
D. Train

Answer C

7) The sun or any star and the planets which move round it is referred to as ____.

A. Sunny system
B. Solar System
C. Solar Plexus
D. Solar power

Answer B

8) How many months of the year have less than 31 days?

A. 1
B. 3
C. 5
D. 7

Answer C

9) The patient was taken to the _____ by the doctor for the surgery.

A. Labour room
B. Laboratory
C. Theatre
D. Ward

Answer C

10) A female sheep is called

A. Kid
B. Fingerling
C. Ewe
D. Ram

Answer C

11) Which of these options is the act of killing oneself deliberately.
A. Poisoning
B. Suicide
C. Homicide
D. Patricide

Answer B

12) A distant object can appear closer if a_____ is used.

A. Microscope
B. Telescope
C. Stethoscope
D. Microphone

Answer B

13) The examination takes place quarterly means the examination takes place

A. Once in four months
B. Once in three months
C. Only in four places
D. Only in three places

Answer B

14) You can catch a glimpse of the queen means _____.

A. You can follow the queen
B. You can get a brief look at the queen
C. The glimpse belong to the queen
D. Queen can be seen always

Answer B

15) Which of these describe the way of life of a group of people.

A. Believe
B. religion
C. Culture
D. Food

Answer C

16) Which of these is not a type of religion.

A. Buddhism
B. Christianity
C. Cannibalism
D. Islam

Answer C

17) The bony framework of an animal is its _____.

A. Shape
B. Skeleton
C. Image
D. Archeologist

Answer B

18) Common salt is chemically called _____.

A. Table Salt
B. Sodium chloride
C. food salt
D. Sodium Carbonate

Answer B

19) Iron can be prevented from rusting by _____.

A. Adding water
B. Painting
C. Exposure to air
D. Adding water and air

Answer B

20) To be able to sing the anthem I must know the _____.
A. Vocals
B. Choir
C. Lyrics
D. Title

ANswer C

21) Which of these diseases is caused by tse - tse fly.
A. Cholera
B. Dysentery
C. Sleeping sickness
D. Malaria

Answer C

22) Which of these does not belong to the group?

A. Dog
B. Goat
C. Rat
D. Hen

Answer D

23) The process of making beer is called_____.

A. Brewing
B. Browning
C. Bearing
D. Boring

Answer A

24) Which of these is an example of body building food.
A. Yam
B. Egg
C. Coke
D. Butter

Answer B

25) Which of these is a good source of vitamin c.
A. Orange
B. Beans
C. Meat
D. Butter

Answer A

26) The period used by the fetus in the womb is called _____ period.

A. Hibernation
B. Gestation
C. Acclimatization
D. Growing

Answer B

27) Which of the professional travels into space.

A. Pilots
B. Divers
C. Astronaut
D. Space wagon

Answer C

28) The rainbow has _____ colours.

A. 5
B. 6
C. 7
D.8

Answer C

29) Which of these does not belong?

A. Teacher
B. Doctor
C. student
D. lawyer

Answer C

30) Divide 22 by half and deduct 4. What do you have?

A. 20
B. 30
C. 40
D. 7
Answer C

31) Tuned and Ade shared a certain sum of money. Tuned got #48 which was three times Ade's share. What was the amount shared?

A. #62
B. #64
C. #144
D. #96
Answer B

32) Great misfortune or disaster like thunderstorm which are not caused by man is called _____.

A. Death problem
B. Natural disaster
C. Industrial disaster
D. artificial disaster

Answer B

33) If your father has two wives, the daughter of the other wife is your _____.

A. Sister
B. Half sister
C. Cousin
D. Step sister

Answer B

34) Electricity does not flow through rubber because it is _____.

A. An insulator
B. A conductor
C. A condenser
D. A circuit

Answer A

35) The excretory system in the body does the work of _____

A. Carrying blood
B. Removing food waste
C. Digesting food
D. Breathing

Answer B

36) A ruler is 30cm long. How many times can it be used to measure a distance of 4.2m?

A. 10
B. 14
C. 140
D. 12
Answer C

37) Which of the instrument is used to measure rainfall.

A. Rain meter
B. rain gauge
C. rain level
D. water rate

Answer B

38) Butter and soap can be made from _____.

A. Cocoa
B. Cotton
C. Palm oil
D. Crude oil

Answer C

39) Which of the following is not a voluntary organization?

A. Boys scout
B. Girls Guild
C. Red Cross
D. Road safety

Answer D

40) A place where people keep their money and Valuables is called _____.

A. Save
B. Security house
C. bank
D. Treasury

Answer C

41) The main implement used in mechanized farming is _____.
A. Cutlass
B. Bull dozer
C. tractor
D. Hoe
ANswer C

42) Which of the following is a member of the nuclear family?

A. Grandmother
B. Aunt
C. Brother
D. Nephew

Answer C

43) Which of these diseases is contagious?

A. Head ache
B. malaria
C. Cough
D. Stomach ache

Answer C

44) For proper ventilation, a house must have _____ .

A. Toilets and bathrooms
B. Furniture and carpet
C. Windows and doors
D. Kitchen and store

Answer C

45) Malaria is a disease transmitted by _____.

A. Water
B. Insect
C. Air
D. Food
Answer B

46) Lizard, crocodile and snake are examples of _____ .

A. Mammals
B. Herbivores
C. Amphibians
D. Reptiles

Answer D

47) The plate _____ by Ayo.

A. Was breaking
B. was broken
C. is broken
D. break

Answer B

48) Nigeria is surrounded by _____ speaking countries.

A. English
B. French
C. German
D. Swahili

Answer B

49) Bello's recent success got into his head. This means it made him _____ .

A. Humble
B. More careful
C. Proud
D. Happy

Answer C

50) Bread is _____ in the oven

A. Made
B. Cooked
C. Dough
D. Baked

Answer D

English Language Past Questions And Answers

Which of the following words can be formed from the words in capital.

1) FINGERPRINTING

A. Finger
B. Printings
C. Fern
D. Granite

Answer C

2) MADELEINE

A. Deed
B. Date
C. Elder
D. Line

Answer D

3) ENVANGELISM

A. manager
B. Glid
C. Slim
D. Ever

Answer C

4) DICTATION

A. Icon
B. Tate
C. Ione
D. Data

Answer A

5) ECONOMICS

A. Economical
B. Come
C. Cooks
D. Song

Answer B

In law, trespass can be: the criminal act of going into somebody else's land or property without permission of the owner or lessee; it is also a civil law tort that may be a valid cause of action to seek judicial relief and possibly damages through a lawsuit. In some jurisdictions trespassing is an offence or misdemeanour covered by a criminal code. In other jurisdictions, it is not considered a crime or penal in nature, property is protected from trespass under civil law and privacy acts. In England and Wales, despite the prevalence of notices asserting that "trespassers will be prosecuted", unless the trespass is aggravated in some way, it will only be a civil wrong. Although criminal and civil trespass laws vary from jurisdiction to jurisdiction, most have the following facets in common: Property owners and their agents (for example, security guards) may only use reasonable force to protect their property. For example, setting booby traps on a property to hurt trespassers or shooting at trespassers are usually strictly forbidden except in extreme circumstances. Not all persons seeking access to property are trespassers. The law recognizes the rights of persons given express permission to be on the property ("licensees") and persons who have a legal right to be on the property ("invitees") not to be treated as trespassers. For example, a meter reader on the property to read the meter is an invitee, as would be a travelling salesperson, or a police officer seeking to execute a warrant.

6) It is very difficult to successfully prosecute someone for trespass.

A. True
B. False
C. Can't say

Answer : C

7) Property is only ever protected from trespass under civil law and privacy acts.

A. True
B. False
C. Can't say

Answer :B

8) In Texas it is legal to use deadly force against trespassers after dark.

A. True
B. False
C. Can't say

Answer : C

9) Invitees are people who have been specifically invited onto the property by the owner.

A. True
B. False
C. Can't say

Answer : B

10) Aggravated trespass is a civil wrong and offenders cannot be prosecuted

A. True
B. False
C. Can't say

Answer : B

Identify the relationship between the word pair in the question.
Select the answer where the word pair shown has the most similar relationship.

9) deplete : decrease
A. shun : avoid
B. overlook : find
C. danger : evade
D. like : detest

Answer : A
Explanation : Deplete and decrease are synonyms. Shun and avoid are synonyms.

10) anaesthetic : numb
A. vaccine : virus
B. disease : drug
C. sedative : drowsy
D. action : lunacy
Answer: C

Explanation : An anaesthetic makes something numb. A sedative makes something drowsy.

11) corrode : acid

A. shoal : bird
B. ocean : wave
C. pack : cat
D. pod : dolphin

Answer : D

Explanation: Heard is the collective noun for cows. Pod is the collective noun for dolphins.

12) evaporate : vapour

A. centrifuge : gas
B. petrify : stone
C. saturate : fluid
D. corrode : acid

Answer : B

Explanation : Vapour may be the result of evaporation. Stone may be the result of petrifaction.

13) welt : blow

A. fall : height
B. strike : pain
C. stain : spill
D. throw : fly

Answer : C
Explanation : A welt is the result of a blow. A stain is the result of a spill.

14) paltry is to substantial as acute is to -------

A. angle
B. redundant
C. obtuse
D. sharp

Answer: C

Explanation : Paltry and substantial are opposites. Acute and obtuse are opposites.

15) chapter is to book as color is to -------

A. hue
B. artist
C. palette
D. spectrum

Answer : D

Explanation : A book is divided into chapters. A spectrum is divided into colors.

16) liability is to asset as expenditure is to -------

A. income
B. payments
C. benefit
D.costs

Answer : A

Explanation : Liability and asset are opposites. Expenditure and income are opposites.

17) sculptor is to marble as painter is to -------

A. easel
B. artist
C. canvas
D. brush

Answer : C

Explanation : A sculptor works with marble. A painter works with canvas.

18) hold is to hatch as room is to -------

A. ship
B. window
C. space
D. door

Answer : D
Explanation : A hatch is the entrance to a hold. A door is the entrance to a room.

Instruction: Identify the relationship between the word group in the question.
Select the answer which fits best with the group.

19) nile, amazon, rhine

A. baltic
B. michigan
C. danube
D. victoria

Answer: C
Explanation: These are all rivers.

20) snake, lizard, tortoise

A. frog
B. crocodile
C. newt
D. toad

Answer : B

Explanation: These are all reptiles.

21) capricorn, aries, aquarius

A. gemini
B. zodiac
C. andromeda
D. astrology

Answer : B

Explanation: These are all signs of the zodiac.

22) ash, beech, elm

A. pine
B. Cactus
C. ivy
D. Oak

Answer : D

Explanation: These are all deciduous trees.

22) diamond, ruby, sapphire

A. gold
B. emerald
C. platinum
D. pearl

Answer : B

Explanation: These are all gemstones.

Identify the relationship between the word pair in the question.
Select the answer where the word pair shown has the most similar relationship.

23) submerge : dip

A. avoid : evade
B. dismiss : ban
C. plead : ask
D. crave : covet

Answer : C

Explanation: To submerge is the extreme of to dip. To plead is the extreme of to ask

24) bulky : streamlined

A. cluttered : neat
B. sleek : fast
C. bloated : sink
D. light : massive

Answer : A

Explanation: If something is bulky, it cannot be streamlined. If it is cluttered it cannot be neat.

25) rook : chess

A. cricket : ball
B. chip : poker
C. football : goal
D. swing : golf

Answer : B
Explanation: A rook is used in a game of chess. A chip is used in a game of poker.

26) satchel : bag

A. foot : shoe
B. cup : mug
C. hand : glove
D. top : hat

Answer : D

Explanation : A satchel is a type of bag. A top hat is a type of hat.

27) cohesion : unity

A. belief : denial
B. dearth : scarcity
C. fear : unknown
D. death : famine

Answer : B

Explanation: Cohesion leads to unity. Dearth leads to scarcity.

28) Choose the word most nearly opposite in meaning to - heed

A. ignore
B. express
C. converse
D. attend

Answer : A

30) Choose the word most nearly opposite in meaning to - frustrate

A. mollify
B. pacify
C. encourage
D. irritate

Answer : C

31) Choose the word most nearly opposite in meaning to - abandon

A. keep
B. discover
C. recover
D. locate

Answer : A

32) Choose the word most nearly opposite in meaning to - mordant

A. serene
B. gentle
C. penetrating
D. acerbic

Answer : B

33) Choose the word most nearly opposite in meaning to - dissonance

A. note
B. conformist
C. chord
D. harmony

Answer : D

34) Choose the word most nearly opposite in meaning to - refute

A. believe
B. prove
C. allow
D. contradict

Answer : B

35) Choose the word most nearly opposite in meaning to - sedentary

A. exciting
B. inanimate
C. wearisome
D. active
Answer : D

36) Choose the word most nearly opposite in meaning to - compromise

A. confrontation
B. concession
C. indulgence
D. allowance

Answer : A

37) Choose the word most nearly opposite in meaning to - opulence

A. magnanimity
B. abstinence
C. moderation
D. poverty

Answer : D

38) Choose the word most nearly opposite in meaning to - deliberate

A. purposeful
B. conscious
C. accidental
D. intentional

Answer : C

39) Choose the word most similar in meaning to - mesmerize

A. contradict
B. fascinate
C. attack
D. confuse

Answer : B

40) Choose the word most similar in meaning to - quirky

A. appreciation
B. ungrateful
C. interruption
D. peculiar
Answer : D

41) Choose the word most similar in meaning to - exonerate

A. deteriorate
B. convey
C. deliberate
D. absolve

Answer : D

42) Choose the word most similar in meaning to - consecrate

A. dedicate
B. decay
C. appease
D. plead

Answer : A

43) Choose the word most similar in meaning to - lament

A. mourn
B. impulse
C. peril
D. fraud

Answer : A

44) Choose the word most similar in meaning to - manipulate

A. gerrymander
B. condescend
C. conciliate
D. deviate

Answer : A

45) Choose the word most similar in meaning to - abstruse

A. simple
B. unadorned
C. painful
D. perplexing
Answer : D

46) Choose the word most similar in meaning to - incorporeal

A. unbiased
B. insubstantial
C. deceptive
D. agricultural

Answer : B

47) Choose the word most similar in meaning to - undermine

A. subvert
B. demand
C. depreciate
D. dishearten

Answer : A

48) Choose the word most similar in meaning to - ignominious

A. thorough
B. senseless
C. discomfiting
D. vague

Answer : C

49) Which word means - to waste away; to wither

A. atrophy
B. shrink
C. desiccate
D. contract

Answer : A

50) Which word means - to understand; to figure out

A. dissemble
B. improvise
C. Cosset
D. fathom
Answer : D